Finding Half and Quarter

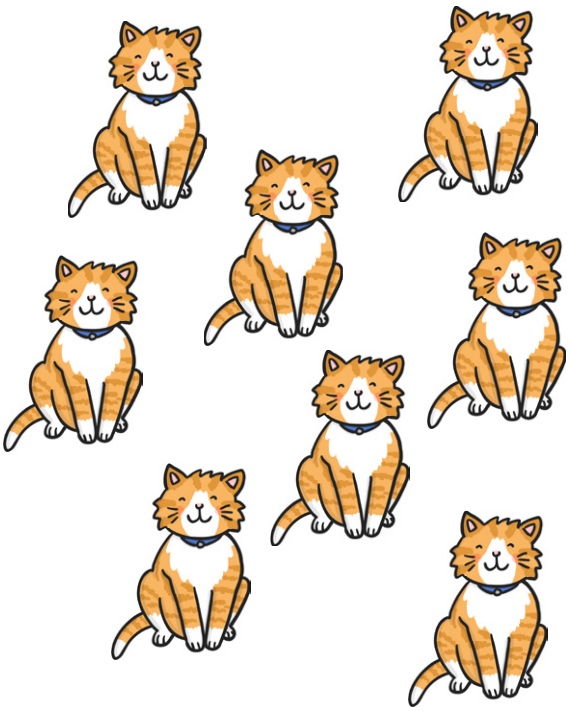

Circle $\frac{1}{4}$ of the cats

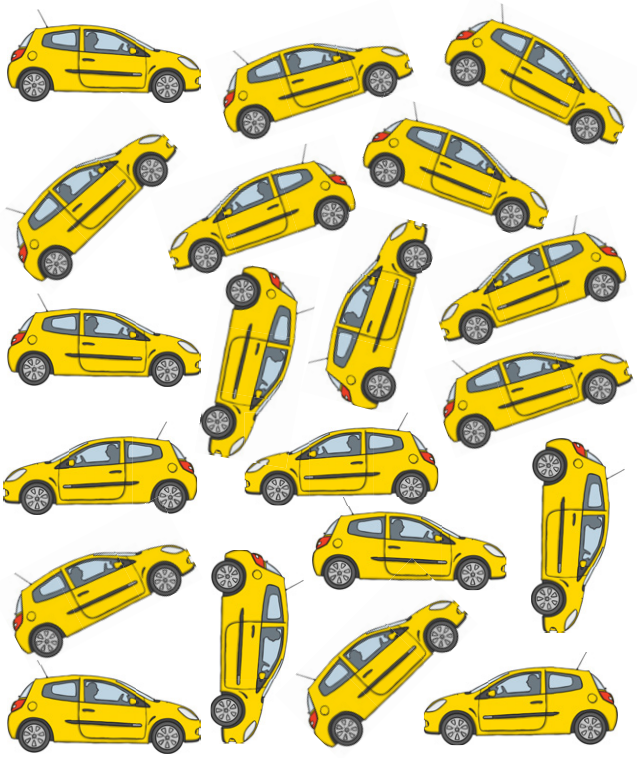

Circle $\frac{1}{4}$ of the cars

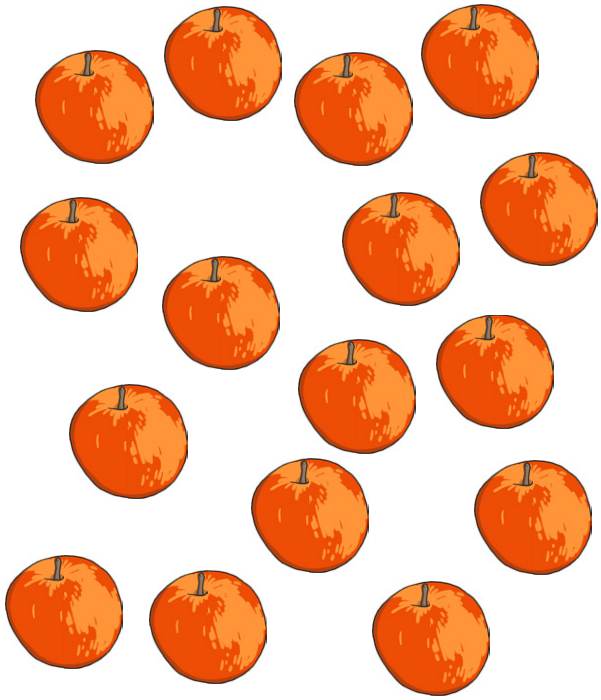

Circle $\frac{1}{4}$ of the apples

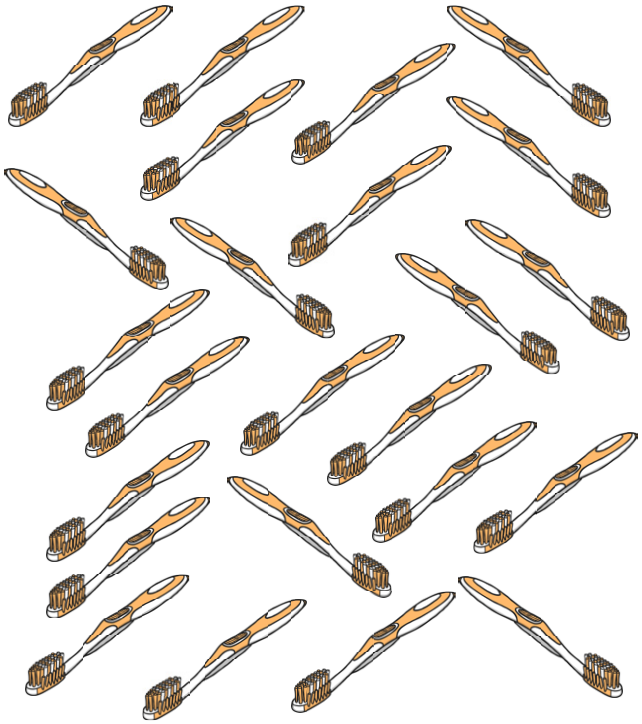

Circle $\frac{1}{4}$ of the toothbrushes

twinkl.co.uk

Finding Half and Quarter

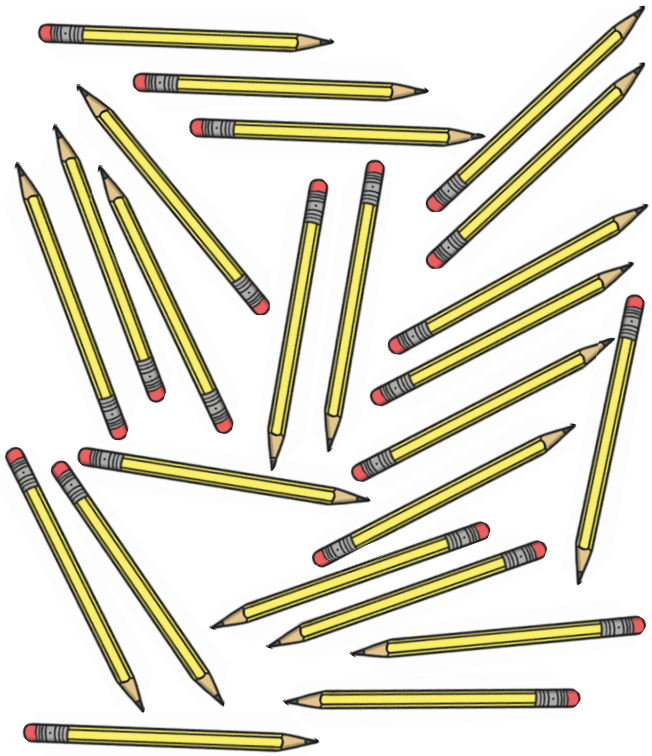

Circle $\frac{1}{4}$ of the pencils

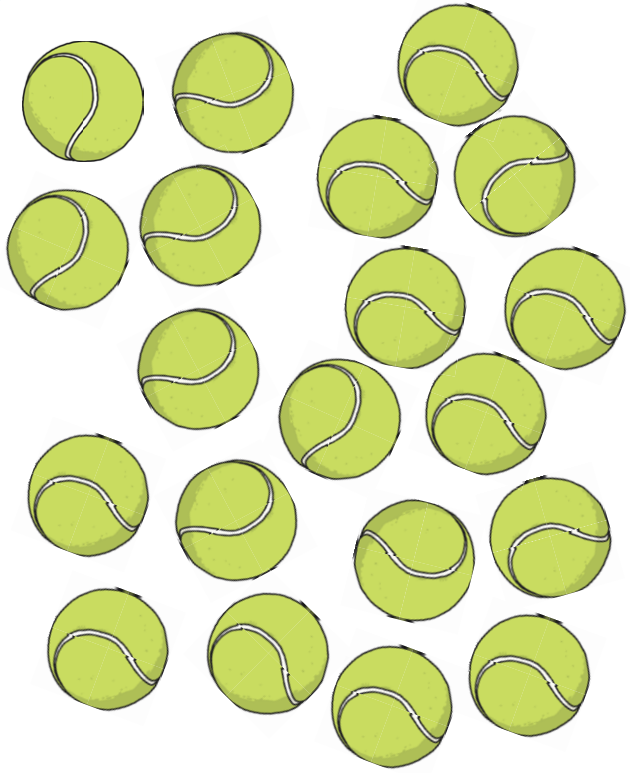

Circle $\frac{1}{2}$ of the tennis balls

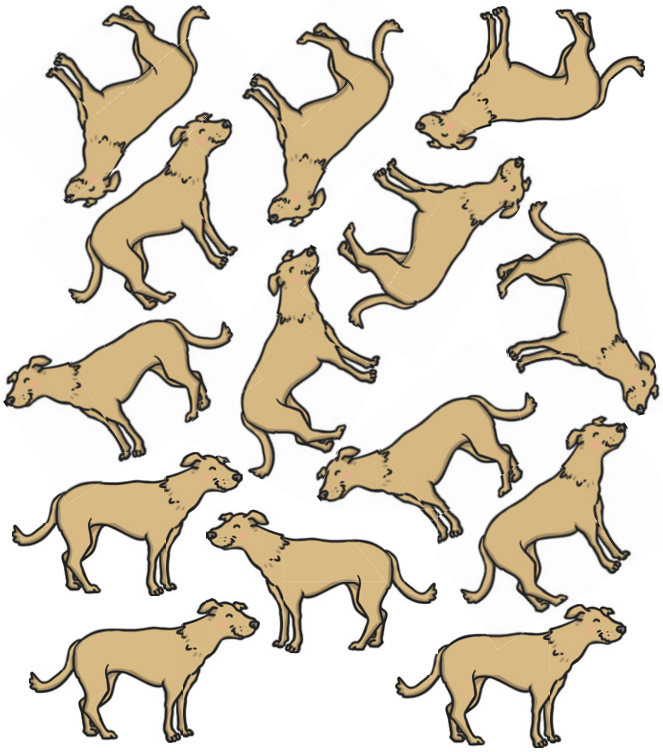

Circle $\frac{1}{2}$ of the dogs

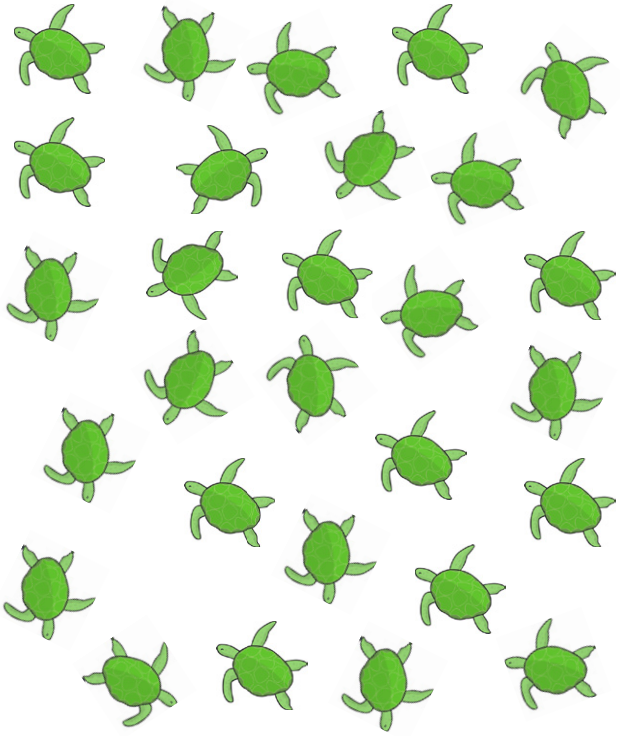

Circle $\frac{1}{4}$ of the turtles

Finding Half and Quarter

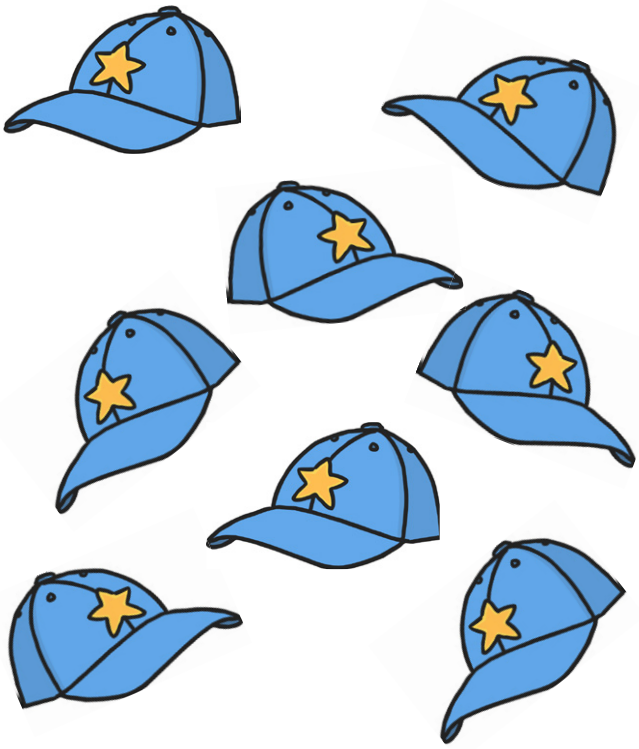

Circle $\frac{1}{4}$ of the caps

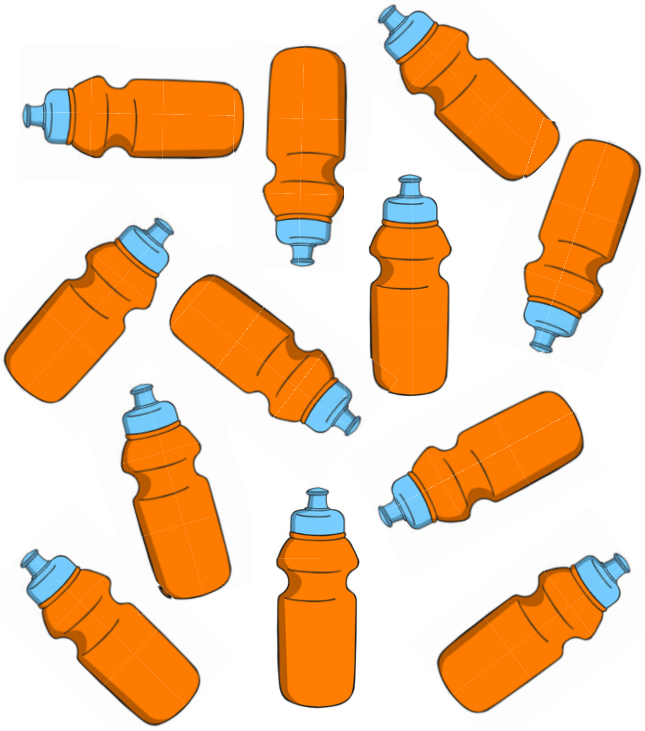

Circle $\frac{1}{2}$ of the bottles

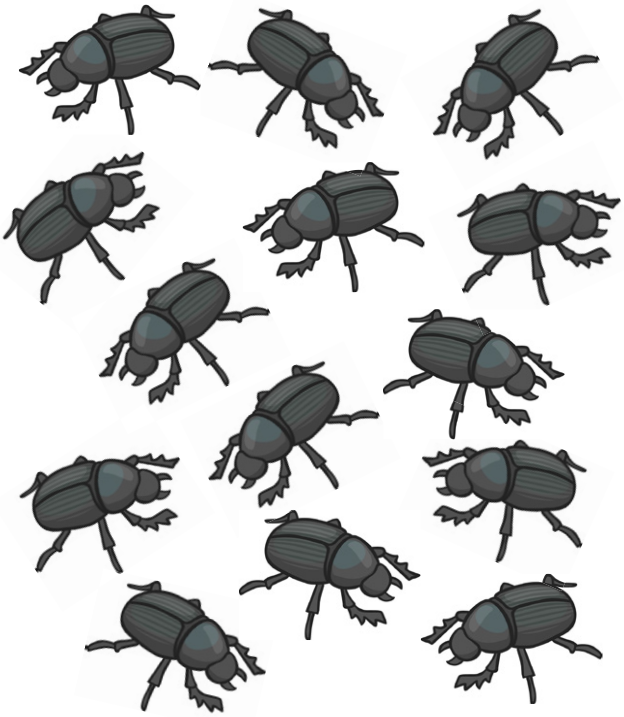

Circle $\frac{1}{2}$ of the beetles

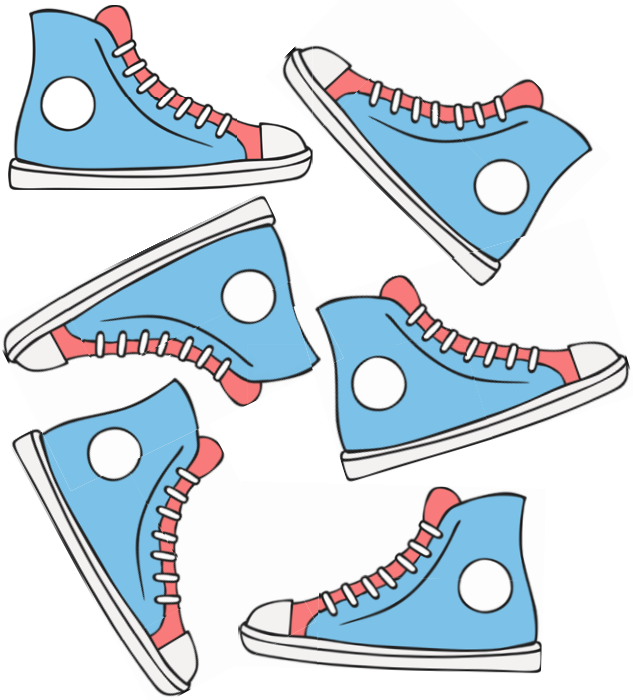

Circle $\frac{1}{2}$ of the shoes

Finding Half and Quarter

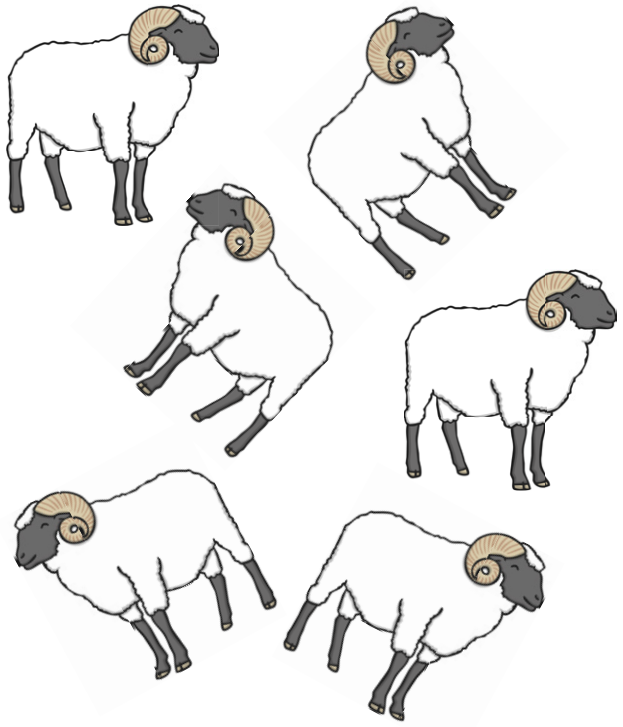

Circle $\frac{1}{2}$ of the sheep

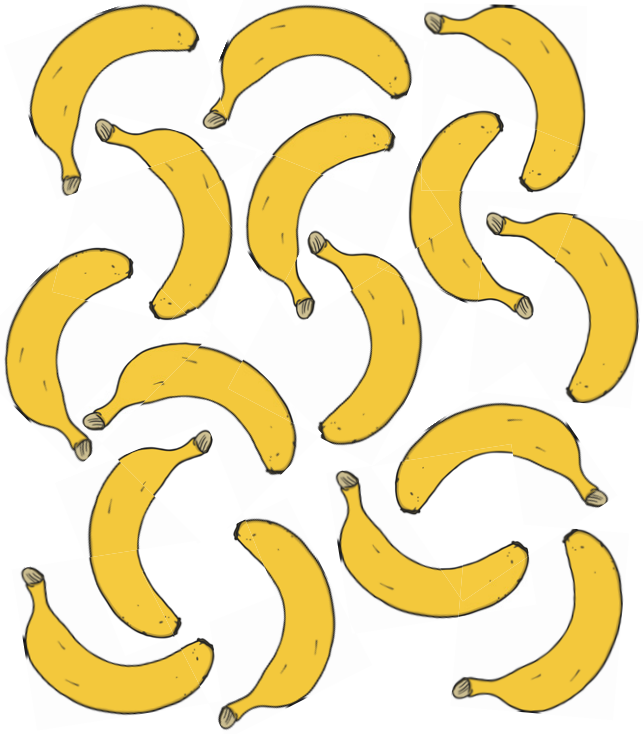

Circle $\frac{1}{4}$ of the bananas

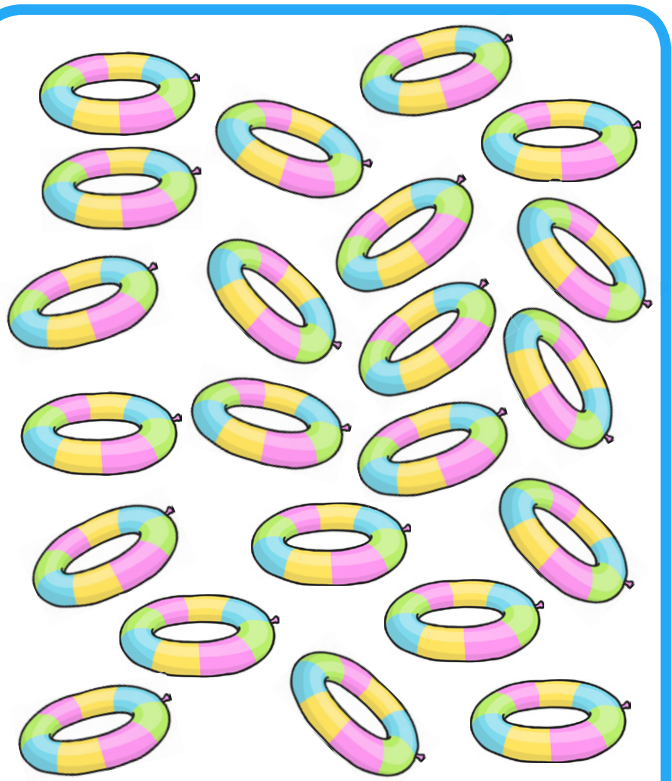

Circle $\frac{1}{2}$ of the rings

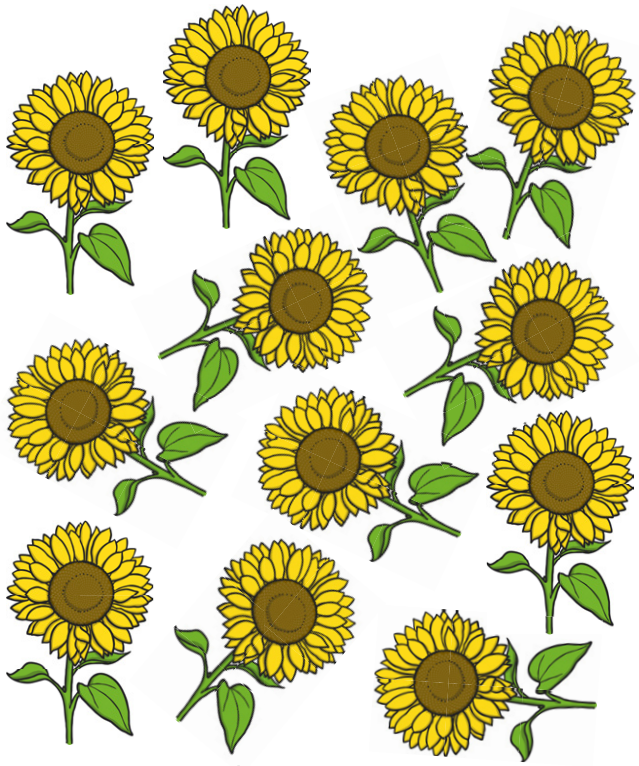

Circle $\frac{1}{4}$ of the flowers

twinkl.co.uk